Can you arrange 6 freckles on Pinocchio's face in different ways?

Name:

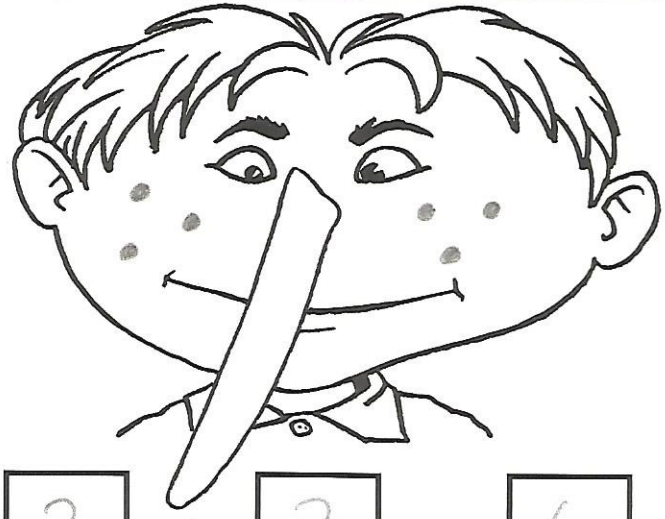

3 + 3 = 6

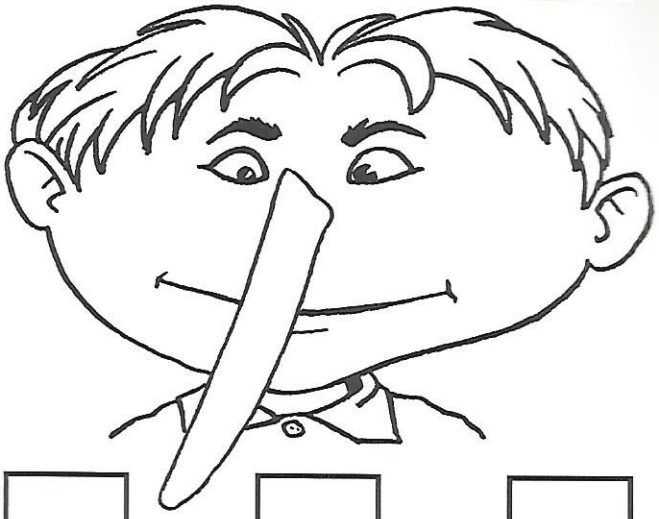

□ + □ = □

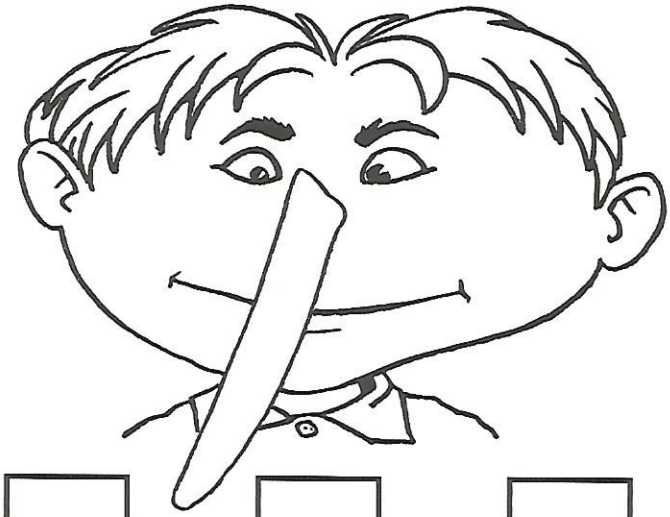

□ + □ = □

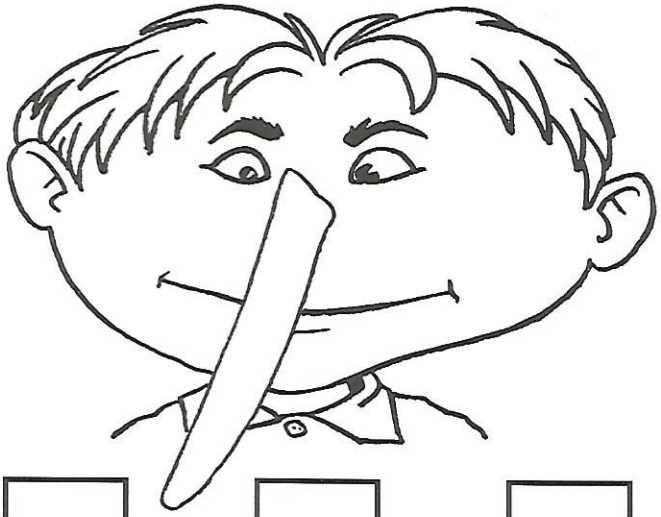

□ + □ = □

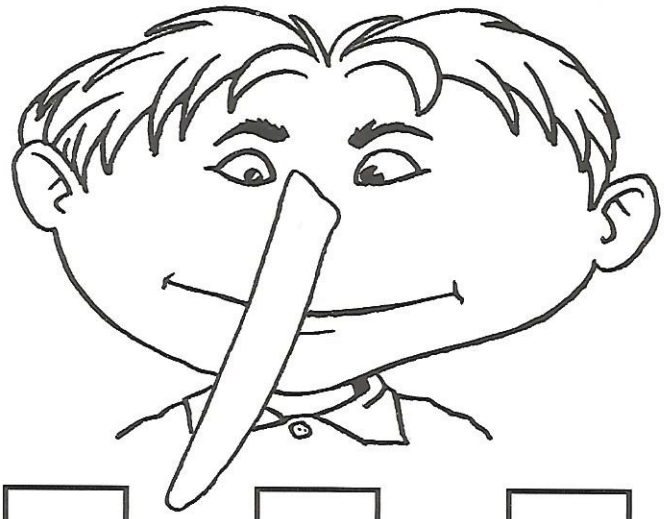

□ + □ = □

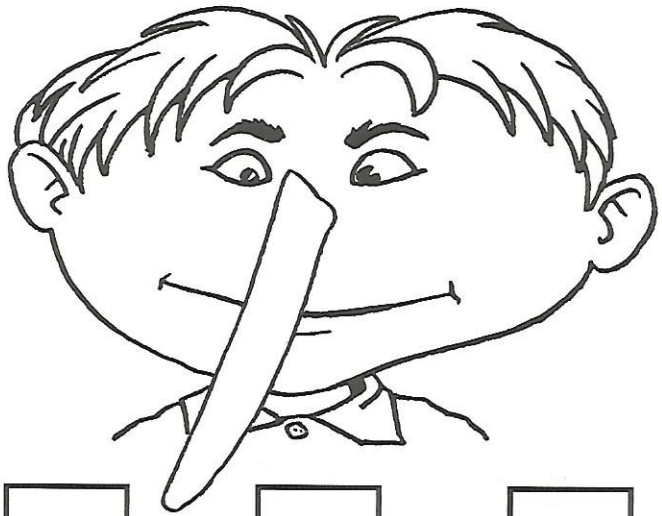

□ + □ = □

New Heinemann Maths 1 © SPMG 1999
Copying permitted for purchasing school only. This material is not copyright free.