# Superhero-Themed Maths Challenge Cards

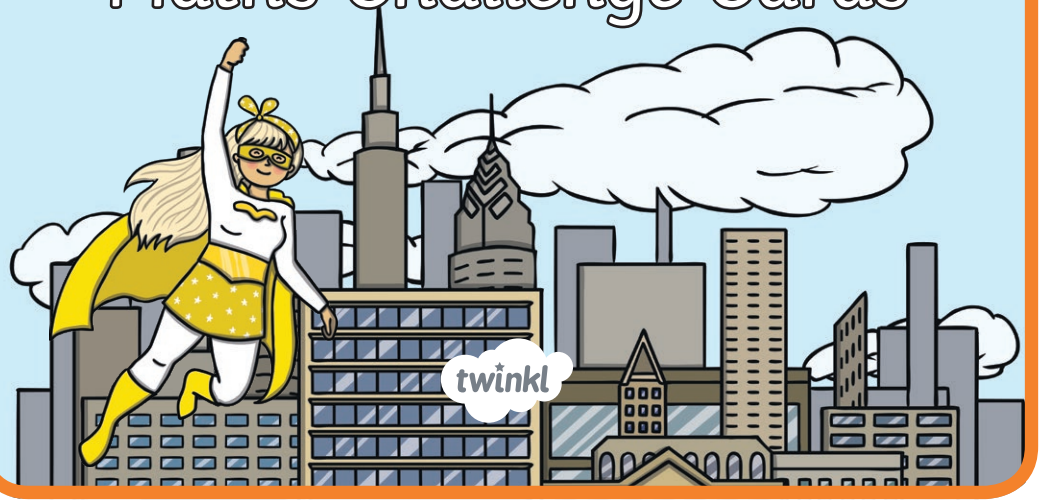




1.

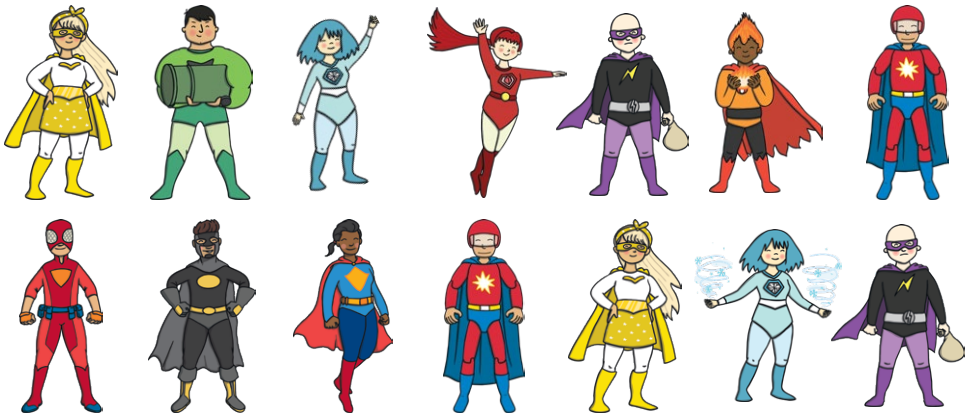

How many superheroes are there? Tell your superhero friends how you found the answer.

twinkl.com



2. Its super-laundry day! Each basket contains 5 superhero costumes that need washing. How many costumes are in the baskets altogether?

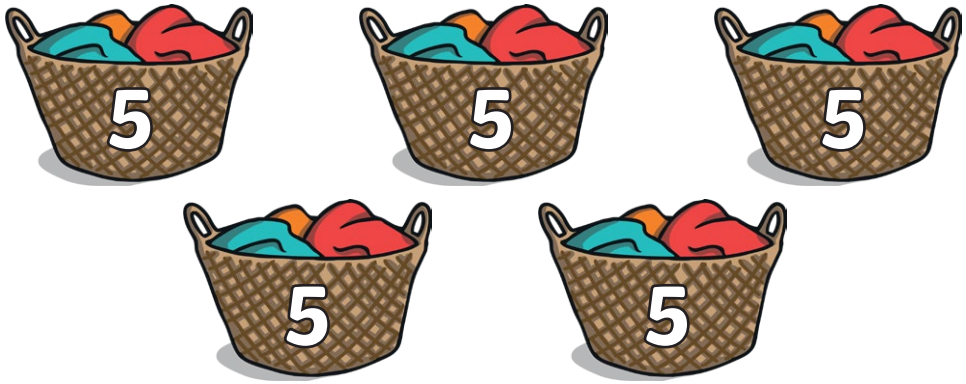


twinkl.com



3. So far this year, superheroes have captured 18 supervillains. If one more is captured, how many supervillains will have been captured altogether?

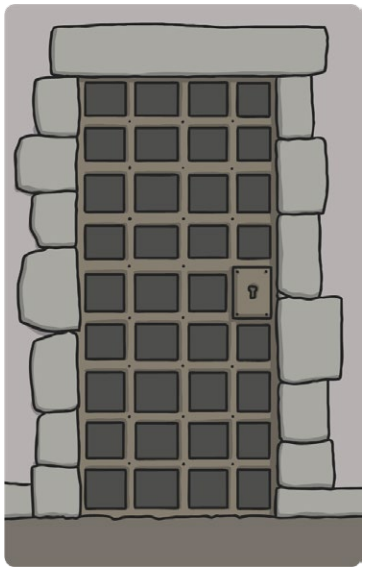

twinkl.com

4.

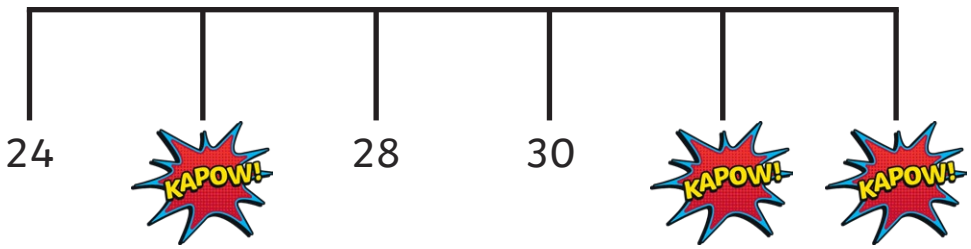

Which numbers are hiding behind the pictures?

Which number did you fill in first? Why?

twinkl.com

Superhero-Themed Maths Challenge Cards

5.

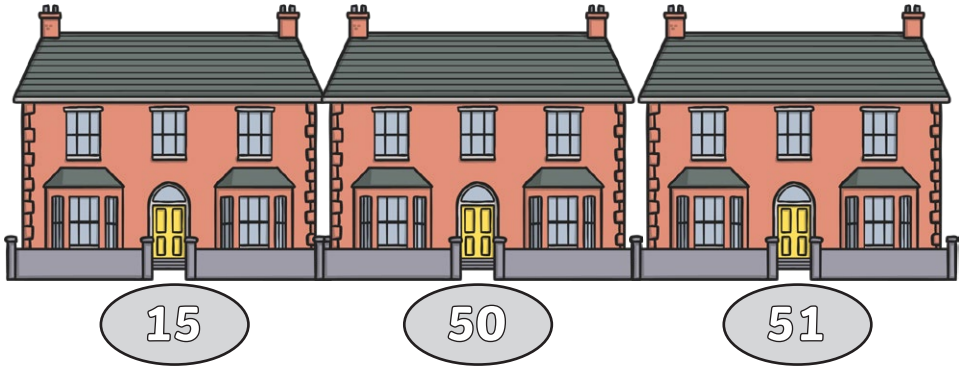

Captain Courage has found out that the Dr Sneaky is hiding at house number fifteen. Which of these houses is he hiding in?

twinkl.com

Superhero-Themed Maths Challenge Cards

6.

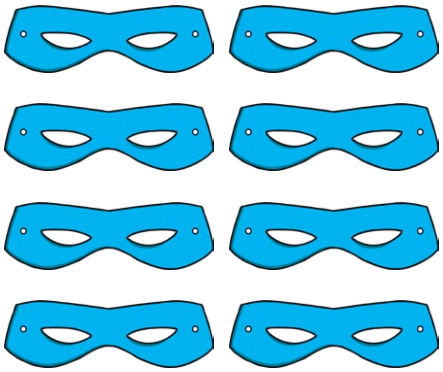

What is the missing number?

+ ☐ = 15

twinkl.com

Superhero-Themed Maths Challenge Cards

7.

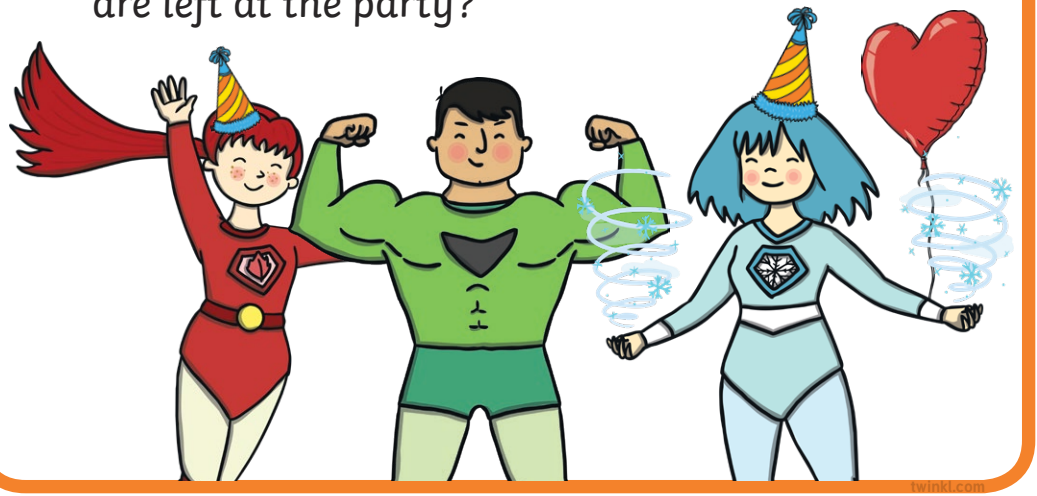

20 superheroes are at a party. 7 of them have to leave early to catch some criminals. How many are left at the party?

twinkl.com

8.

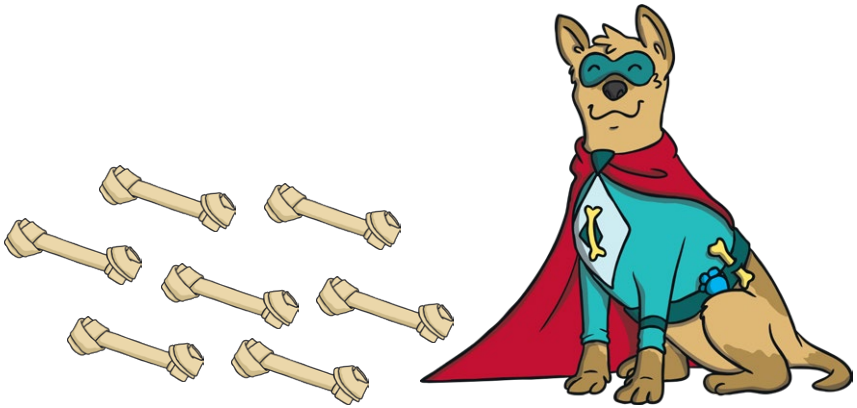

Blue the Super Dog has buried 14 bones equally in 2 holes. How many bones has he buried in each hole?

twinkl.com



9.

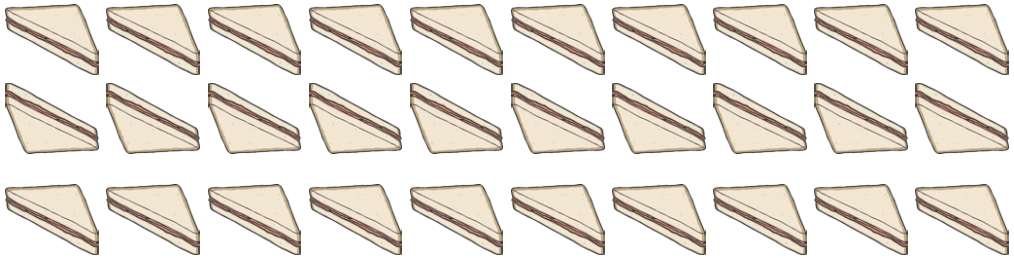

10 superheroes are at their secret base having lunch. Each superhero eats 3 sandwiches. How many sandwiches were eaten altogether?

twinkl.com



10.

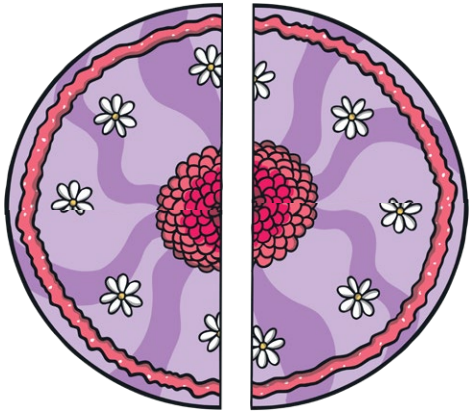

Its Ms Awesome's birthday! She eats $\frac{1}{2}$ of her cake at her party. How much cake does she have left?

twinkl.com



11.

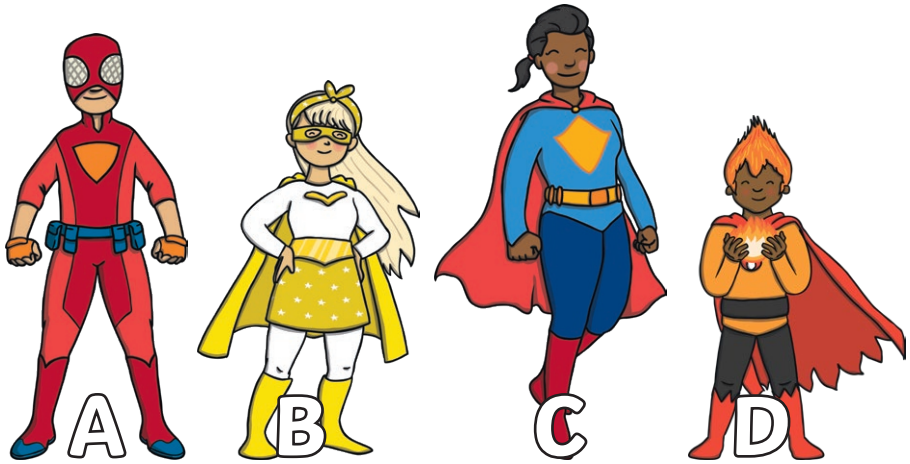

Put the superheroes in order of height from shortest to tallest.

twinkl.com

12.

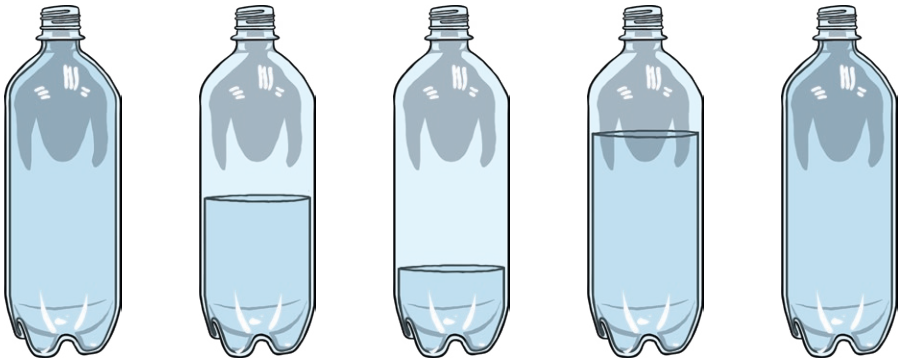

Professor Skull has made a new potion to weaken superheroes! He says that this potion is the one in the bottle that is half full. Which is his potion?

twinkl.com



13.

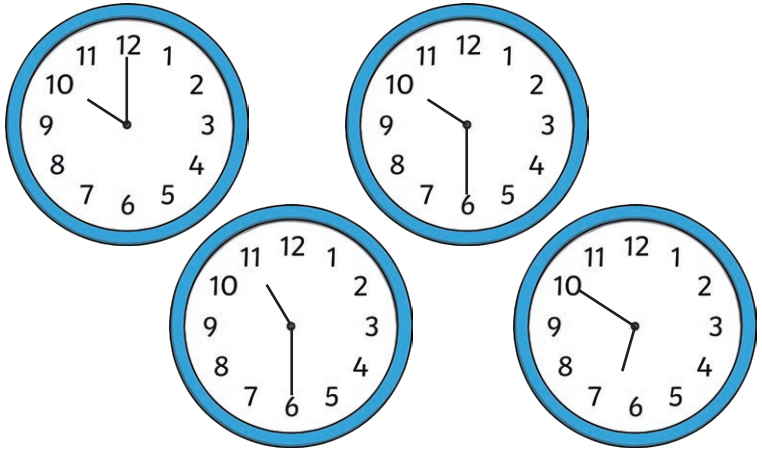

Super Stan has to collect his medal at half past 10. Which clock shows half past 10?

twinkl.com



14.

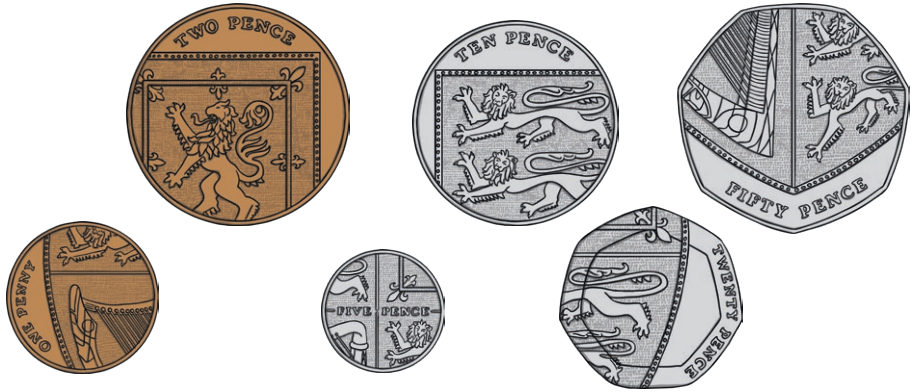

Mr Marvellous wants to buy a new cape which costs 15p. Circle the coins he can use to buy the cape.

twinkl.com



15.

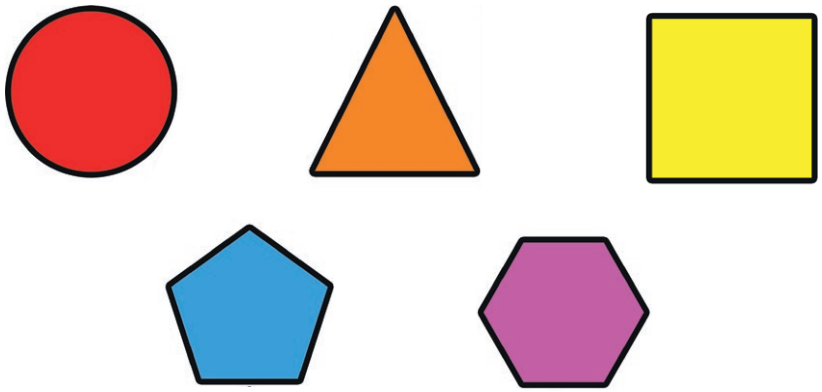

Flame Girl wants to design a new superhero logo. She wants it to be a pentagon. Which shape should she use?

twinkl.com

16.

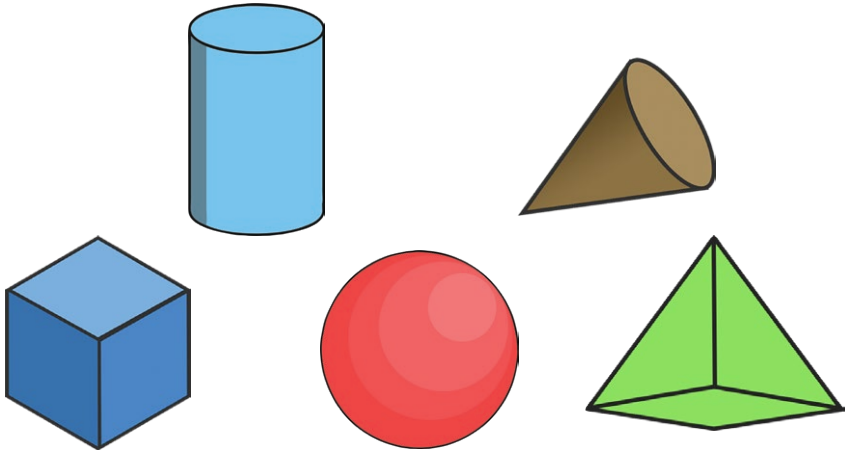

Mr Doom has built a cone shaped evil lair. Which shape is his new lair?

twinkl.com

Superhero-Themed Maths Challenge Cards

17.

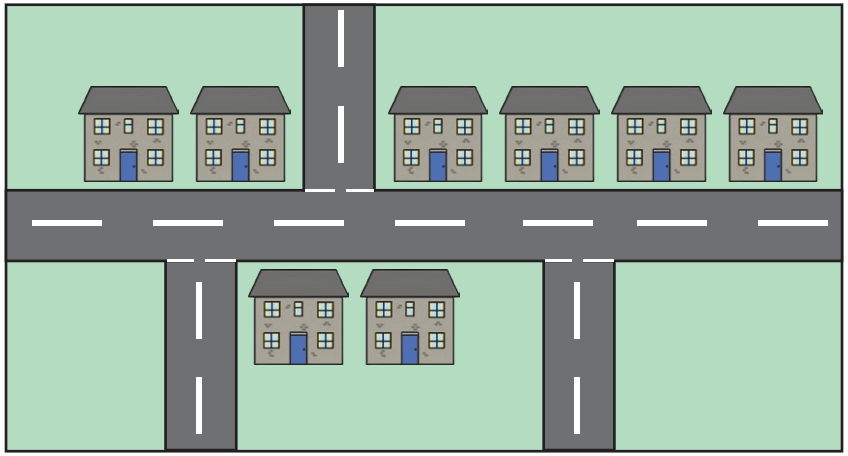

Captain Courage's hideout is in the 2nd house on the right. Circle where his hideout it.

twinkl.com

# Answers

1. 14 superheroes

2. 30 costumes

3. 19 supervillains

4. 26, 32 and 34 are hidden

5. 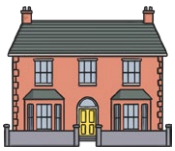

15

6. The missing number is 7

7. 13 superheroes are left at the party

8. 7 bones in each hole

9. 30 sandwiches

10. $\frac{1}{2}$ of the cake is left

11. 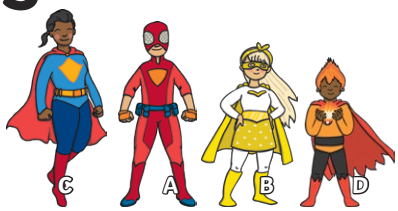


12. 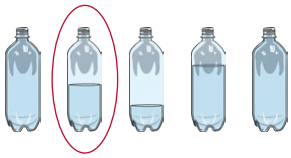

13. 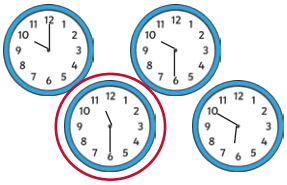

14. 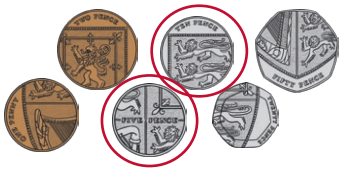

15. 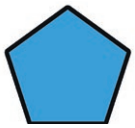

16. 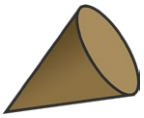

17. 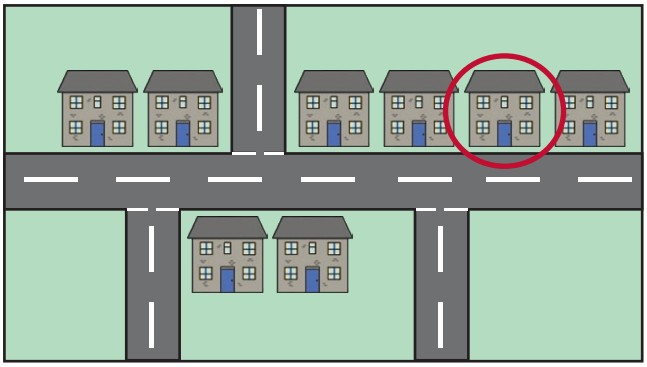

twinkl.com